MODEL PAPER
BASED ON BITSAT – 2012
MATHEMATICS

Q 1.

If α, ß are the roots of $ax^2 + bx + c = 0$, then $-1 / \alpha$, $1 / ß$ are the roots of

(a) $ax^2 - bx + c = 0$

(b) $cx^2 - bx + a = 0$

(c) $cx^2 + bx + a = 0$

(d) $ax^2 - bx - c = 0$

Q 2.

The number of real roots of the equation $(x - 1)^2 + (x + 2)^2 + (X - 3)^2 = 0$ is

(1)

(b) 2

(c) 3

(d) None of these

Q 3.

If S is the set containing values of x satisfying $[x]^2$ 5[x] 6 ≤ 0, where [x] denotes GIF, then S contains

(a) (2,4)

(b) (2,4]

(c) [2,3]

(d) [2,4]

Q 4.

Seven people are seated in a circle, How many relative arrangements are possible ?

(a) 7!

(b) 6!

(c) ${}^7P_6$

(d) ${}^7C_6$

Q 5.

In how many ways can 4 people be seated on a square table, one on each side?

(a) 4!

(b) 3!

(c) 1

(d) None of these

Q 6.

Four different items have to be placed in three different boxes. In how many ways can it be done such that any box can have any number of items?

(a) 3^4

(b) 4^3

(c) ${}^4P_3$

(d) ${}^4C_3$

Q 7.

What is the probability that, if a number is randomly chosen from any 31 consecutive natural numbers. it is divisible by 5?

(a) 6 / 31

(b) 7 / 31

(c) 6 / 31 or 7 / 31

(d) None of these

Q 8.

The mean of a binomial distribution is 5, then its variance has to be

(a) > 5

(b) = 5

(c) < 5

(d) = 25

Q 9.

If a is the single A.M. between two numbers a and b and S is the sum of n A.M.'s between them, then S / A depends upon

(a) n, a, b

(b) n, a

(c) n, b

(d) n

Q 10.

$2^{\frac{1}{4}}4^{\frac{1}{8}}8^{\frac{1}{16}}16^{\frac{1}{32}}$ … upto ∞ equal to

(a) 1

(b) 2

(c) $\frac{3}{2}$

(d) $\frac{5}{2}$

Q 11.

The odds in favor of India winning any cricket match is 2 : 3. What is the probability that if India plays 5 matches, it wins exactly 3 of them?

(a) ${}^5C_3\left(\frac{2}{5}\right)^2\left(\frac{3}{5}\right)^3$

(b) ${}^5C_3\left(\frac{2}{3}\right)^2\left(\frac{1}{3}\right)^3$

(c) ${}^5C_3\left(\frac{2}{5}\right)^3\left(\frac{3}{5}\right)^2$

(d) ${}^5C_3\left(\frac{2}{3}\right)^2\left(\frac{1}{3}\right)^2$

Q 12.

For an A.P., $S_{2n} = 3\ S_n$. The value of $\frac{S_{3n}}{S_n}$ is equal to

(a) 4

(b) 6

(c) 8

(d) 10

Q 13.

$1 + \sin x + \sin^2 x + \sin^3 x + \ldots 4 + 2\sqrt{3}$. $0 < x < \pi$, $x \neq \frac{\pi}{2}$ then x =

(a) $\frac{\pi}{6}, \frac{\pi}{3}$

(b) $\frac{\pi}{6}, \frac{5\pi}{6}$

(c) $\frac{\pi}{3}, \frac{2\pi}{3}$

(d) $\frac{\pi}{3}, \frac{5\pi}{6}$

Q 14.

$\sum_{n=0}^{1} \frac{(\log_e X)^2}{n!} =$

(a) X^2

(b) x

(c) $\log_e (1 + x)$

(d) $\log_e X^2$

Q 15.

The ends of a line segment are P (1, 3) and Q (1, 1). R is a point on the line segment PQ such that PR : QR = 1 : λ, If R is an interior point of the parabola $y^2 = 4x$, then

(a) λϵ (0,1)

(b) $\lambda \epsilon \left(-\frac{3}{5}, 1\right)$

(C) $\lambda \epsilon \left(-\frac{1}{2}, -\frac{3}{5}\right)$

(d) None of these

Q 16.

Set of values of which $\frac{\tan 3x - tan2x}{1 + tan3x\ tan2x} = 1$is true is

(a) φ

(b) $n\pi + \frac{\pi}{4}$, $n \in Z$

(c) $\left(\frac{\pi}{4}\right)$

(d) $2n\pi + \frac{\pi}{4}$, $n \in Z$

Q 17.

The distance between the lines $3x + 4y = 9$ and $6x + 8y + 15 = 0$ is

(a) $\frac{3}{10}$

(b) $\frac{33}{10}$

(c) $\frac{33}{5}$

(d) None of these

Q 18.

Let A = (3, - 4), B(1, 2) and P -= (2k – 1, 2k +1) is a variable point such that PA + PB is the minimum. Then

k is

(a) $\frac{7}{9}$

(b) 0

(c) $\frac{7}{8}$

(d) None of these

Q 19.

The length of the y-intercept made by the circle $x^2 + y^2 – 4x – 6y – 5 = 0$ is

(a) 6

(b) $\sqrt{14}$

(c) $2\sqrt{14}$

(d) 3

Q 20.

If $x + y = k$ is normal to $y^2 = 12x$, then k =

(a) 3

(b) 6

(c) 9

(d) None of these

Q 21.

The number of values of c such that the straight line y = 4x + c touches the curve $\frac{X^2}{4} + y^2$ = 1 is

(a) 0

(b) 1

(c) 2

(d) infinite

Q 22.

$\left|\frac{\sqrt{3}+i}{(1+i)(1+\sqrt{3}i)}\right|$ =

(a) 1

(b) $\sqrt{2}$

(c) $\frac{1}{2}$

(d) $\frac{1}{\sqrt{2}}$

Q 23.

Locus of the point z satisfying Re $\left(\frac{1}{z}\right)$ = k, k is a non-zero real number, is

(a) a straight line

(b) a circle

(c) an ellipse

(d) a hyperbola

Q 24.

The points of z satisfying arg$\frac{Z-1}{z+2} = \frac{\pi}{4}$lies on

(a) an arc of a circle

(b) a parabola

(c) an ellipse

(d) a straight line

Q 25.

The coefficients of the (3r)th term and the (r +2)th term in the expansion $(1 + x)^{2n}$ are equal, then

(a) n = 2r

(b) n = 3r

(c) n = 2r + 1

(d) None of these

Q 26.

$S = 1 + \frac{3}{1!} + \frac{5}{2!} + \frac{7}{3!} + \ldots \infty$

(a) 2e

(b) e

(c) e – 1

(d) 3e

Q 27.

If a = 13, b = 12, c = 5 in ΔABC, then $\sin\frac{A}{2} =$

(a) $\frac{1}{\sqrt{5}}$

(b) $\frac{2}{3}$

(c) $\sqrt{\frac{32}{35}}$

(d) $\frac{1}{\sqrt{2}}$

Q 28.

$2\tan^{-1}\left(\frac{3}{4}\right) =$

(a) $\sin^{-1}\frac{24}{25}$

(b) $\sin^{-1}\frac{12}{13}$

(c) cos+-1$\left(\frac{25}{24}\right)$

(d) $\cos^{-1}\left(\frac{12}{13}\right)$

Q 29.

Two of straight lines have the equations y2 + xy – 12x2 = 0 and ax2 + 2hxy +by2 = 12x2 = 0 and common among them if.

(a) a = -3(2h+3b)

(b) a = 8(h – 2b)

(c) a = 2 (b + h)

(d) Both (a) and (b)

Q 30.

If circle passes through the point (3, 4) and cutes x2 + y2 = 9 orthogonally, then the locus of its centre is 3x + 4y = λ. Then λ =

(a) 11

(b) 13

(c) 17

(d) 23

Q 31.

For what value of x, the matrix A is singular

A = $\begin{bmatrix} 3-x & 2 & 2 \\ 2 & 4-x & 1 \\ -2 & -4 & -1-x \end{bmatrix}$

(a) x = 0, 2

(b) x = 1, 2

(c) x = 2, 3

(d) x = 0, 3

Q 32.

If 7 and 2 are two roots of the following equation $\begin{vmatrix} x & 3 & 7 \\ 2 & x & 2 \\ 7 & 6 & x \end{vmatrix} = 0$, then its third root will be

(a) -9

(b) 14

(c) $\frac{1}{2}$

(d) None of these

Q 33.

Period of f(x) = sin4 x + cos4 x

(a) π

(b) $\frac{\pi}{2}$

(c) 2π

(d) None of these

Q 34.

The range of logn (sin x)

(a) (- ∞ , ∞)

(b) (- ∞ - ∞)

(c) (- ∞, 0]

(d) (- ∞, 0)

Q 35.

$\lim_{x \to 0} \frac{1-\cos(1-\cos x)}{x^4}$ is equal to

(a) $\frac{1}{8}$

(b) $-\frac{1}{8}$

(c) $\frac{2}{3}$

(d) $\frac{3}{2}$

Q 36.

Let y = log sin (X2), 0 < x ≤ $\frac{\pi}{2}$. The value of

$\frac{dy}{dx}$ at x = $\frac{\sqrt{\pi}}{2}$ is

(a) 0

(b) 1

(c) $\frac{\pi}{4}$

(d) $\sqrt{\pi}$

Q 37.

For the curve x = t2 – 1, y = t2 – t tangent is parallel to x- axis where

(a) t = 0

(b) t = $\frac{1}{\sqrt{3}}$

(c) t = $\frac{1}{2}$

(d) t = - $\frac{1}{\sqrt{3}}$

Q 38.

f(x) = x3 – 6x2 + 12x – 16 is strictly decreasing for

(a) x ϵ R.

(b) x ϵ R – (1)

(c) x ϵ R+

(d) x ϵ φ

Q 39.

The value of b for which the function f(x) = sinx – bx + c is a strictly decreasing function ∀x ϵ R is

(a) b ϵ (-1, 1)

(b) b ϵ (- ∞, 1)

(c) b ϵ (1, ∞)

(d) b ϵ [1, ∞)

Q 40.

Maximum value of the expression 2 sinx + 4cosx + 3 is

(a) $2\sqrt{5} + 3$

(b) $2\sqrt{5} - 3$

(c) $\sqrt{5} + 3$

(d) None of these

Q 41.

If sin θ = 3sin(θ + 2α), then the value of tan (θ + α) + 2tan α is

(a) 3

(b) 2

(c) 1

(d) 0

Q 42.

A = $\begin{bmatrix} 1 & 2 \\ 3 & 4 \end{bmatrix}$, B = $\begin{bmatrix} 2 & 1 \\ 3 & 4 \end{bmatrix}$ then | (BT AT)-1| is equal to

(a) 10

(b) $\frac{1}{10}$

(c) 1

(d) -1

Q 43.

if $\sqrt{1 + X^2}$ + $\sqrt{1 + y^2}$ = a then find $\frac{dy}{dx}$ =

(a) $\sqrt{\frac{1-Y^2}{1-x^2}}$

(b) $-\frac{x}{y}\sqrt{\frac{1+Y^2}{1+x^2}}$

(c) $\sqrt{\frac{X^2-1}{y^2-1}}$

(d) None of these

Q 44.

Length of the subtangent to the curve y = ex/a is

(a) ex/a

(b) a

(c) $\frac{2}{a}$

(d) None of these

Q 45.

The value of c of mean value theorem when f(x) = x3 – 3x – 2 in [-2, 3] is

(a) $\sqrt{\frac{7}{3}}$

(b) $\sqrt{\frac{3}{7}}$

(c) $\frac{\sqrt{7}}{3}$

(d) $\frac{\sqrt{3}}{7}$

Q 46.

A gold coin has a charge of + 10-4 C, The number of electrons removed from it is

(a) 106

(b) 1.6 x 1010

(c) 1.6 x 1025

(d) 1.6 x 10

Q 47.

A small sphere of mass m and electric charge q, is suspended by a light thread. A second sphere carrying a charge q2 is placed directly below the first sphere at a distance 'd' away. Then

(a) tension in thread may reduce to zero if the spheres are positively charged

(b) tension in thread may reduce to zero if the spheres are oppositely charged

(c) tension in thread can never be zero

(d) tension in thread is independent of the nature of the charges

Q 48.

A pitch ball covered with a tin foil having a mass m kg hangs by a fine silk thread of length ℓ metres in an electric field E. When the ball is given an electric charge of q coulomb, is stands out d metres apart from the vertical line . The magnitude of an electric field will be

(a) $\frac{mgd}{\sqrt{\ell^2 - d^2}}$

(b) $\frac{mgd}{q\ell}$

(c) $\frac{mg\ell}{q\sqrt{\ell^2 - d^2}}$

(d) $\frac{mgd}{q\sqrt{\ell^2 - d^2}}$

Q 49.

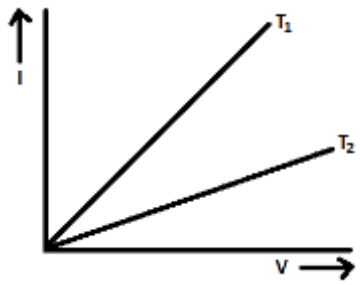

The current I and voltage V graphs for a given metallic wire of two different temperatures T1 and T2 are

shown in the following figure. It is concluded that

(a) T1 > T2

(b) T1 < T2

(c) T1 = T2

(d) T1 = 2T2

Q 50.

The resistance of a 20 cm long wire is 5 Ω. The wire is stretched to form a uniform wire of 40 cm length. The resistance now will be

(a) 5 Ω

(b) 10 Ω

(c) 20 Ω

(d) 200 Ω

Q 51.

If a copper wire is stretched to make its radius decrease in its resistance is approximately

(a) 0.1 %

(b) 0.2 %

(c) 0.4 %

(d) 0.8 %

Q 52.

When a charged particle is acted on only by a magnetic force, its

(a) potential energy changes

(b) its kinetic energy changes

(c) total energy changes

(d) energy does not change

Q 53.

A positively charged particle projected towards east is deflected towards north by a magnetic field. The field may be

(a) towards west

(b) towards south

(c) upwards

(d) downwards

Q 54.

The permanent magnetic moment of the atoms of a material is not zero. The material

(a) must be paramagnetic

(b) must be diamagnetic

(c) must be ferromagnetic

(d) may be paramagnetic

Q 55.

A paramagnetic material is kept in a magnetic field. The field is increased till the magnetization becomes constant. If the temperature is now decreased. the magnetization

(a) will decrease

(b) will increase

(c) remain constant

(d) may increase or decrease

Q 56.

A metallic wire bent in form of a semi-circle of radius 0.1 m is moved in a direction parallel to its plane, but perpendicular to a magnetic field B = 20m T with a velocity of 10m/sec. What is the induced e.m.f. in wire ?

(a) 4 x 10-3 volts

(b) 4 x 10-2 volts

(c) 4 x 10-1 volts

(d) None of these

Q 57.

A glass rod of length ℓ moves with a velocity v in a uniform magnetic field B. what will be the emf induced in the rod

(a) Zero

(b) 0.01 volts

(c) 0.1 volts

(d) None of these

Q 58.

A 10 µF capacitor is connected across a 200 V 50 Hz A.C. supply. The peak current through the circuit is

(a) 0.6 A

(b) 0.6 $\sqrt{2}$ A

(c) (0.6 √2) A

(d) 0.6 $\frac{\pi}{2}$A

Q 59.

An alternating voltage E = 200 $\sqrt{2}$ sin (100t) is connected to a 1 μF capacitor through an A.C. ammeter. The reading of the ammeter shall be

(a) 10 mA

(b) 20 mA

(c) 40 mA

(d) 80 mA

Q 60.

The first diffraction minima due to a single slit diffraction is at θ = 30° for a light of wavelength 5000 Å. The width of the slit is

(a) 5 x 10-5 cm

(b) 10 x 10-5 cm

(c) 2.5 x 10^{-5} cm

(d) 1.25 x 10^{-5} cm

Q 61.

A beam of light of wavelength 600 nm from a distant source falls on a single slit 1.00 mm wide and the resulting diffraction pattern is observed on a screen 2 M away. The distance between the first dark fringe on either side of the central maxima is

(a) 1. 2 cm

(b) 1.2 mm

(c) 2.4 cm

(d) 4.8 mm

Q 62.

A concave mirror of focal length F produces a real image n times the size of the object. The distance of the object from the mirror is

(a) (n – 1) F

(b) (n + 1) F

(c) $\frac{n+1}{n}$ F

(d) $\frac{n-1}{n}$ F

Q 63.

An object is placed at a distance of 2f from a concave mirror. Light reflected from the mirror falls on a plane mirror. The distance of the plane mirror from the concave mirror equals f. The distance of the final image from the concave mirror (due to reflection at both concave and plane mirror) is

(a) f

(b) $\frac{f}{2}$

(c) 2f

(d) zero

Q 64.

A body starts from rest and moves with a uniform acceleration. The ratio of the distance covered in n sec is

(a) $\frac{2}{n} - \frac{1}{n^2}$

(b) $\frac{1}{n^2} - \frac{1}{n}$

(c) $\frac{2}{n^2} - \frac{1}{n}$

(d) $\frac{1}{n} - \frac{1}{n^2}$

Q 65.

The range of a projectile when launched at angle θ is same as when launched at angle 2θ. What is the value of θ ?

(a) 15°

(b) 30°

(c) 45°

(d) 60°

Q 66.

A balloon is descending at constant acceleration α, The mass of the balloon is M. When a mass m is released from the balloon, it starts rising with the same acceleration α. Assuming that the volume does not change when the mass is released, when is the value of m?

(a) $\frac{\alpha}{\alpha+g}$ M

(b) $\frac{2\alpha}{\alpha+g}$ M

(c) $\frac{\alpha+g}{\alpha}$ M

(d) $\frac{\alpha+g}{2\alpha}$M

Q 67.

A heavy block of mass M is slowly placed on a conveyer belt moving with a speed v. the coefficient of friction between the block and the belt is μ. Through what distance will the block slide on the belt ?

(a) $\frac{v}{\mu g}$

(b) $\frac{v^2}{\mu g}$

(c) $\frac{v}{2\mu g}$

(d) $\frac{v^2}{2\mu g}$

Q 68.

Under the action of a force, a 2 kg body moves such that its position x as a function of time is given by x = $\frac{t^3}{3}$ where x is in metre and t I second. The work done by the force in the first 2 s is

(a) 1,600 J

(b) 160 J

(c) 16 J

(d) 1.6 J

Q 69.

Three particles of mass M each are placed at corners of an triangle of side 'd' if the sides are increased to '2d' then

(a) The P.E. = $-\frac{3GM^2}{2d}$

(b) Work done = $\frac{3GM^2}{2d}$

(c) Work done = $\frac{GM^2}{2d}$

(d) P.E. = $\frac{-3GM}{2d}$

Q 70.

The de Broglie wavelength of a neutron when its kinetic energy is K, is λ. What will be its wavelength when its kinetic energy is 4k?

(a) $\frac{\lambda}{4}$

(b) $\frac{\lambda}{2}$

(c) 2λ

(d) 4 λ

Q 71.

According to Bohr's theory. the radius of the nth orbit of an atom of atomic number Z is proportional to

(a) $\frac{n^2}{z^2}$

(b) $\frac{n^2}{z}$

(c) $\frac{n}{z}$

(d) n2z2

Q 72.

When $^{235}_{92}$U undergoes fission , 0.1 % of its original mass is changed into energy, How much energy is released if 1 kg of $^{235}_{92}$U undergoes fission?

(a) 9 x 1010 J

(b) 9 x 1011 J

(c) 9 x 1012 J

(d) 9 x 1015 J

Q 73.

The alternating current gain of a junction transistor in common base arrangement is 0.98. what is the change in the base current corresponding to a change of 4 mA in the emitter current and change of 4.9 mA in the collector current ?

(a) 0.1 mA

(b) 0.2 mA

(c) 0.3 mA

(d) 0.4 mA

Q 74.

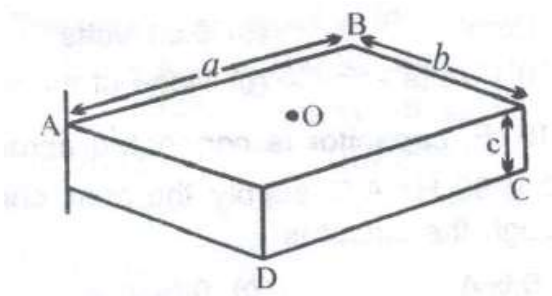

Fig. shows a uniform solid block of mass M and edge lengths a, b and c. its M.I about an axis through one edge and perpendicular (as known) to the large face of the block

(a) $\frac{M}{3}$ (a2 + b2)

(b) $\frac{M}{4}$ (a2 + b2)

(c) $\frac{7M}{12}$ (a2 + b2)

(d) $\frac{M}{12}$ (a2 + b2)

Q 75.

A thick walled hollow sphere has outer radius R. it rolls down an inclined plane without slipping. And its speed at the bottom is v. if the inclined plane is frictionless and the sphere slides down without rolling. Its speed at the bottom will be 5v/4. What is the radius of gyration of the sphere ?

(a) $\frac{R}{\sqrt{2}}$

(b) $\frac{R}{2}$

(c) $\frac{3R}{4}$

(d) $\frac{\sqrt{3R}}{4}$

Q 76.

How much force is required to produce an increase of 0.2% in the length of a brass wire of diameter 0.6 mm? (Young's modulus for brass = 0.9 x 1011 N / m2)

(a) nearly 17 N

(b) nearly 34 N

(c) nearly 51 N

(d) nearly 68 N

Q 77.

A liquid drops at temperature T, isolated from its surroundings, breaks into a number of droplets. The temperature of the droplets will be

(a) equal to T

(b) greater than T

(c) less than T

(d) either (a), (b), or (c) depending on the surface tension of the liquid

Q 78.

In SHM the net force towards mean position is related to its displacement (x) from mean position by the relation

(a) $F \propto x$

(b) $F \propto \frac{1}{x}$

(c) $F \propto x2$

(d) $F \propto \frac{1}{x^2}$

Q 79.

The acceleration (a) of SHM at mean position is

(a) zero

(b) $\propto x$

(c) $\propto x2$

(d) None of these

Q 80.

When the temperature of air rises by 3 K from 300 K, what is the percentage rise in the velocity of sound?

(a) 0.5%

(b) 1 %

(c) 2 %

(d) None of these

Q 81.

A tuning fork vibrating with a sonometer having 20 cm wire produces 5 beats per beat frequency does not change. If the length of the wire is changed to 21 cm. the frequency of tuning fork is

(a) 200 Hz

(b) 210 Hz

(c) 205 Hz

(d) 25 Hz

Q 82.

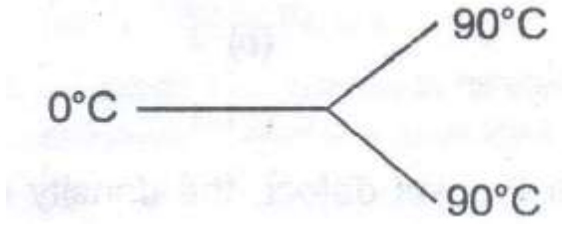

Three rods made of the same material and having the same cross-section have been joined as shown in the fig. Each rod is of the same length. The left and right ends are kept at 0°C and 90°C respectively. The temperature of the junction of the three rods will be

(a) 45°C

(b) 60°C

(c) 30°C

(d) 20°C

Q 83.

If γ be the ratio of specific heats of a perfect gas, the number of degrees of freedom of a molecule of the gas is:

(a) $\frac{25}{2}(\gamma - 1)$

(b) $\frac{3\gamma-1}{2\gamma-1}$

(c) $\frac{2}{\gamma-1}$

(d) $\frac{9}{2}(\gamma - 1)$

Q 84.

An ideal gas heat engine operates in Carnot cycle between 227°C and 127°C. It absorbs 6×10^4cal of heat at higher temperature. Amount of heat converted to work is:

(a) 2.4×10^4cal

(b) 6×10^4cal

(c) 1.2×10^4cal

(d) 4.8×10^4cal

Q 85.

In a room where the temperature is 30°C, a body cools from 61°C to 59°C in 4 min. The time (in min) taken by the body to cool from 51°C to 49°C will be

(a) 4

(b) 6

(c) 5

(d) 8

CHAMISTRY

Q 86.

The energy of first excited state of Li^{2+} will be

(a) 13.6 eV

(b) 27.2 eV

(c) 30.6 eV

(d) 40.8 eV

Q 87.

Which of the following phenomena will occur when two atoms of the elements having same spin of electron approach for bonding?

(a) Orbital overlap will not occur

(b) bonding will not occur

(c) Both (a) and (b) are correct

(d) None of these is correct

Q 88.

The number of octahedral sites per sphere in fcc structure are

(a) 8

(b) 4

(c) 2

(d) 1

Q 89.

Due to Frenkel defect, the density of ionic solids

(a) decreases

(b) increases

(c) does not change

(d) change depends on crystal structure

Q 90.

For the given electrolyte A_xB_y , the degree of dissociation 'α' can be given as

(a) $\alpha = \frac{i-1}{x+y-1}$

(b) i (1 α) + xα + yα

(c) $\alpha = \frac{1-i}{1-x \quad y}$

Q 91.

The efficiency of a heat engine is maximum when

(a) temperature of sink > temperature of source

(b) temperature of source > temperature of sink

(c) the difference between temperature of source and sink is very high

(d) None of these

Q 92.

If three faradays of electricity is passed through the solution of $AgNO_3$, $CuSO_4$ and $AuCl_3$, the molar ratio of the cations deposited at the cathodes will be

(a) 1 : 1 : 1

(b) 1 : 2 : 3

(c) 3 : 2 : 1

(d) 6 : 3 : 2

Q 93.

A gas 'X' at 1 atm is bubbled through a solution containing a mixture of 1 M Y and 1 M Z at 25° C. If standard reduction potential of Z > Y > Y X, then

(a) Y will oxidize X and not Z

(b) Y will oxidize Z and not X

(c) Y will oxidize both X and Z

(d) Y will reduce both Z and Z

Q 94.

The rate constant of a chemical reaction can be increased by

(a) decreasing the temperature

(b) increasing the temperature

(c) increasing concentration of reactants

(d) decreasing concentration of reactants

Q 95.

Consider the two equations at a particular temperature $2N_2 o_5 \rightarrow 4NO_2 + o_2$

$N_2 o_5 \rightarrow 2NO_2 + \frac{1}{2} o_2$

If E_1 and E_2 represents the activation energy for the first and second reaction respectively then

(a) $E_1 > E_2$

(b) $E_1 < E_2$

(c) $E_1 = 2E_2$

(d) $E_1 = E_2$

Q 96.

Which one of the following is an example of a hydrophilic colloidal sol?

(a) sulphur

(b) $As_2 S_3$

(c) gold sol

(d) starch

Q 97.

In $P_4 O_{10}$ the number of oxygen atoms attached to each phosphorus atom is

(a) 2

(b) 3

(c) 4

(d) 5

Q 98.

Which of the following compound acts both ass an oxidizing as well as reducing agent?

(a) SO_2

(b) MnO_2

(c) $Al_2 O_3$

(d) CrO_3

Q 99.

Green vitriol is

(a) $CuSO_4$

(b) $CuSO_4 . 7H_2O$

(b) $CuSO_4 . 5H_2O$

(d) $FeSO_4 . 7H_2O$

Q 100.

Only lanthanide which is radioactive is

(a) Sn

(b) Yb

(c) Pm

(d) Eu

Q 101.

When $^{27}_{13}$AI is bombarded with α particles, a radioactive isotope of phosphorus $^{30}_{15}$P with the emission of … is formed

(a) neutrons

(b) protons

(c) positrons

(d) electrons

Q 102.

A freshly prepared radioactive source of half life period 2 hours, emits radiations of intensity which is 64 times the permissible safe level. The minimum time after which it would be possible to work with this source is

(a) 6 hours

(b) 12 hours

(c) 24 hours

(d) 48 hours

Q 103.

Which of the following has the highest paramagnetism?

(a) $[Cr (H_2 O)_6]^{3+}$

(b) $[Fe (H_2 O)_6]^{2+}$

(c) $[Cu (H_2 O)_6]^{2+}$

(d) $[Zn (H_2 O)_6]^{2+}$

Q 104.

Which of the following will form an octahedral complex?

(a) d^4 (low spin)

(b) d_8 (high spin)

(c) d_6 (low spin)

(d) all of these

Q 105.

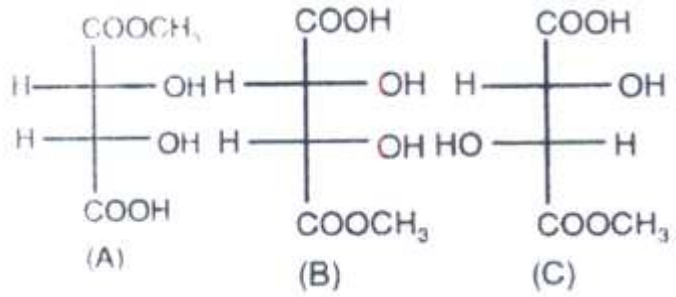

The correct statement about A, B, C is

(a) A and B are identical

(b) A and B are diastereomers

(c) A and C are enantiomers

(d) A and B are enantiomers

Q 106.

Phenol and benzoic acid can be distinguished by

(a) aqueous $NaHCO_3$

(b) aqueous $NaNO_3$

(c) aqueousNaOH

(d) conc. $H_2 SO_4$

Q 107.

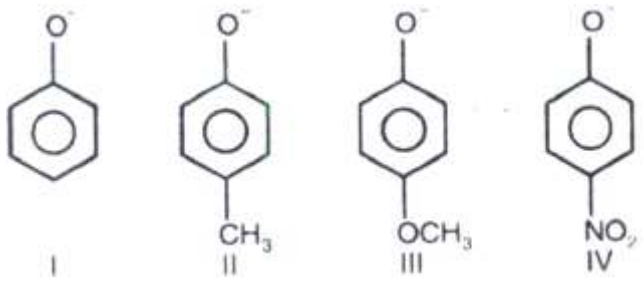

(a) I > II > III > IV

(b) IV > I > II > III

(c) I > II > IV > III

(d) II > III > IV > I

Q 108.

When acetaldehyde is heated with Fehling's solution, it gives a precipitate of

(a) Cu

(b) CuO

(c) Cu + Cu_2 O + CuO

(d) Cu_2 O

Q 109.

The principal organic product formed in the reaction $CH_2 = CH\ (CH_2)_8\ COOH + HBr \xrightarrow{Perozide}$ is

(a) $CH_3CH(Br)\ (CH_2)_8\ COOH$

(b) $CH_2 = CH\ (CH_2)_8COBr$

(c) $CH_2Br(CH_2)_9\ COOH$

(d) $CH_2 = CH\ (CH_2)_7CHBrCOOH$

Q 110.

Secondary nitroalkanes on treatment with nitrous acid form

(a) nitrolic acids

(b) carboxylic acids

(c) pseudonitroles

(d) ketones

Q 111.

In HS , I , $R – NH_2$, NH_3, the order of proton accepting tendency will be

(a) $I^- > NH_3 > R – NH_2 > HS$

(b) $NH_3 > R – NH_2 > HS^-\ I$

(c) $R – NH_2 > NH_3 > HS^- > I$

(d) $HS^-\ R – NH_2 > NH_3 > I$

Q 112.

In vulcanization of rubber

(a) sulphur reacts to form new compound

(b) sulphur cross links are introduced

(c) sulphur forms a very thin protective layer over rubber

(d) All the statement are correct

Q 113.

Which of the following does not represent a disaccharide?

(a) Maltose

(b) Sucrose

(c) Lactose

(d) Dextrose

Q 114.

Which one of the following vitamins contains a metal atom ?

(a) Riboflavin

(b) Vitamin B_{12}

(c) antiseptic

(d) anti-malarial

Q 115.

Veronal, a barbiturate drug is used as

(a) antihistamine

(b) sedative

(c) antiseptic

(d) anti-malarial

Q 116.

Gay Lussac's law of gaseous volume is derived from

(a) law of definite properties

(b) law of multiple properties

(c) law of reciprocal properties

(d) experimental observation

Q 117.

One litre flask contains air, water vapour and small amount of liquid water at pressure of 200 mm Hg. If this is connected to another one litre evacuated flask, what will be the final pressure of the gas mixture to be 50° C.

(Aqueous tension at 50° C = 93 mm Hg)

(a) 120.56 mm

(b) 230 mm

(c) 146.5 mm

(d) 109.4 mm

Q 118.

The correct order of decreasing ionic radius among the following anions would be

(a) Se^{2-}, I, Br, F, O^{2}

(b) F^{-} , Br, O^{2}, Se^{2-} , I^{-}

(c) I, Se^{2-} , Br, O^{2-}, F

(d) F^{-}, O^{2-}, Br^{-}, Se^{2-}, I^{-}

Q 119.

$I_2 + I^{-} \rightleftharpoons I_3^{-}$ This reaction is set up in aqueous medium. We start with 1 mole of I_2 and 0.5 mole of I^{-} in 1 L flask. After equilibrium, the excess of $AgNO_3$ gave 0.25 mole of yellow ppt. Then the equilibrium constant is

(a) 1.33

(b) 2.66

(c) 2.00

(d) 3.00

Q 120.

At 90° C, pure water has $[H^+] = 10^{-6}$ M. The value of K_w at 90° C is

(a) 10^{-6}

(b) 10^{-8}

(c) 10^{-12}

(d) 10^{-14}

Q 121.

Nitrogen dioxide cannot be obtained by heating

(a) $Pb(NO_3)_2$

(b) $Cu(NO_3)_2$

(c) $AgNO_3$

(d) KNO_3

Q 122.

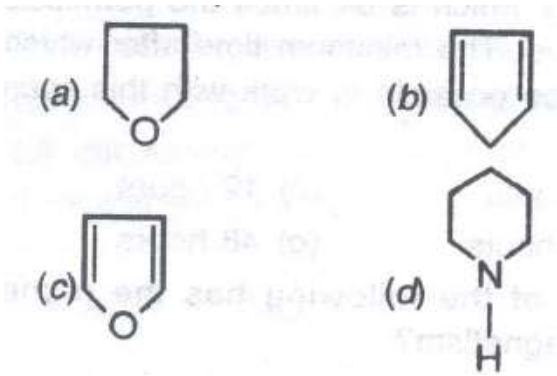

Which of the following is heterocyclic aromatic species?

Q 123.

Which of the following halides undergoes nucleophilic substitution most readily?

(a) p – H_3 CC_6 H_4 Cl

(b) o – $MeOC_6H_4Cl$

(c) p – ClC_6H_4Cl

(d) $C_6H_5CH(Cl)CH_3$

Q 124.

Dumas' method involves the determination of nitrogen content in the organic compound in the form of

(a) NH_3

(b) N_2

(c) NaCN

(d) $(NH_4)_2SO_4$

Q 125.

Group V cations are precipitated in form of carbonates by $(NH_4)_2\ CO_3$. Why can we not use Na_2CO_3 instead of $(NH_4)_2\ CO_3$?

(a) Because $Na_2\ CO_3$ will precipitate $MgCO_3$

(b) Because Na_2CO_3 is insoluble in water

(c) Because it is an ionic compound

(d) None of these

LOGICAL REASONING

Q 126.

In a certain code language MADRAS is coded as 'ARSARS', THEN HOW WILL 'MUMBAI' be coded in that language?

(a) U B M U B M

(B) U B I U B I

(C) M U M M U M

(D) M B A M B A

Q 127.

Find the last number of the following number series 10, 8, 16, 13, 39, 35, ?

(a) 75

(b) 100

(c) 130

(d) 140

Q 128.

If ‘x’ means subtract, ‘÷’ means multiply, ‘+’ means divide and ‘ - ’ means add, then which of the following would result in a value of 10.

(a) 15 + 12 x 3 ÷ 2 – 3

(b) 15 x 12 ÷3 + 2 – 3

(c) 15 + 12 x 3 – 2 ÷ 3

(d) 15 x 12 + 3 ÷ 2 – 3

Direction (Q. 129 – 130): In these questions, there are two sets of figures. The Problem Figures and the Answer Figures. The four Problem Figures make a series. That means they change from left to right in a specific order. The questions is, if the figures continue to change in the same order, what should be the third figure, so that the series is completed?

Study the following problem based on series.

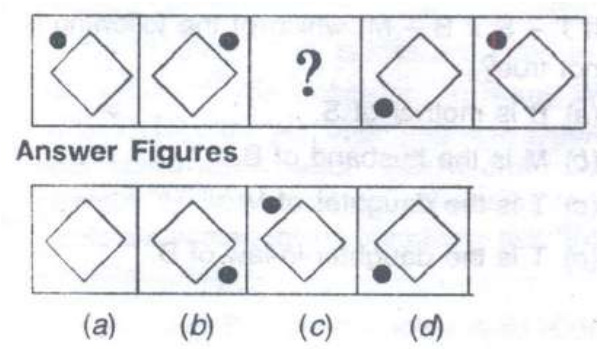

Study the position of the dot in all the Problem Figures. Note that it keeps moving around the square in the clockwise direction, Where would it be in the third position? If you observe in the second figure, the dot is at the upper right corner and in the fourth figure the dot is at the bottom left corner. Hence, in the third figure, it should be at the bottom right corner. Therefore, the answer is b.

Now, solve the following questions.

Q 129

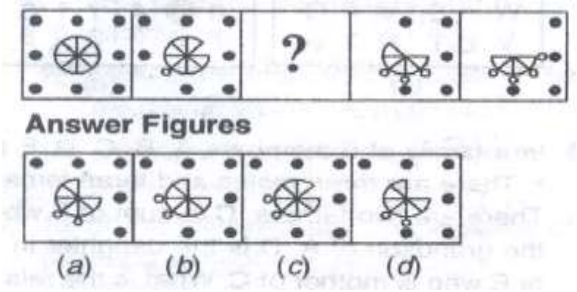

Problem Figures

Q 130.

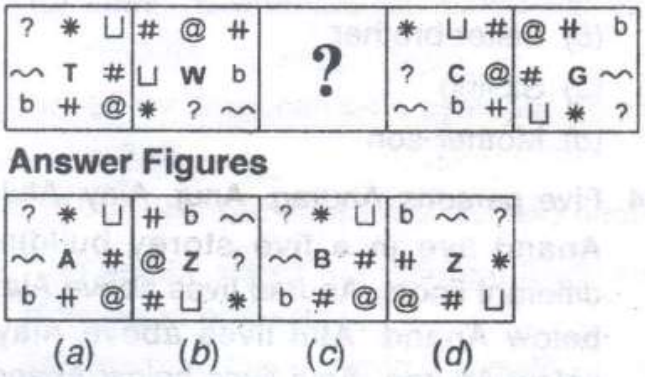

Problem Figures

Direction (Q. 131 - 132): In each of the following problems a related pair of figures is following by five numbered pairs of figures. Selected the pair that has a similar relationship to that of original pair. The best answer is to be selected from the given choices.

Q 131.

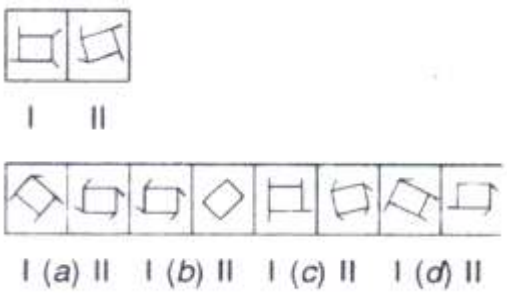

Q 132.

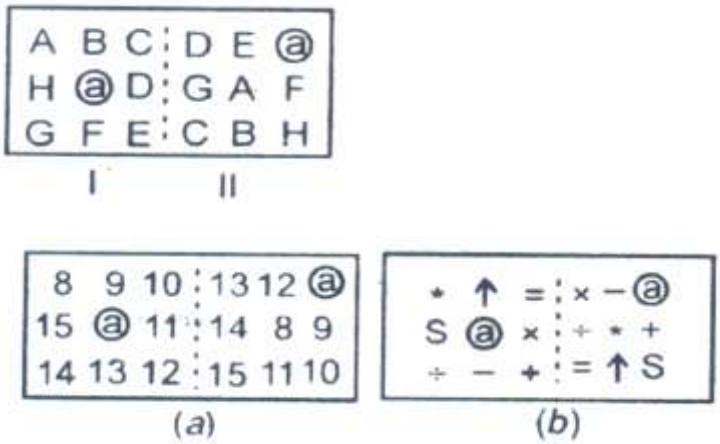

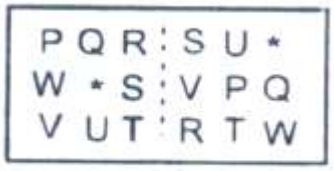

(c)

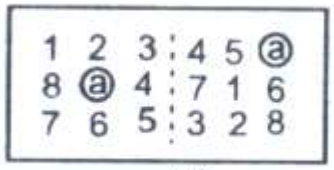

(d)

Q 133.

In a family of 6 members A, B, C, D, E and F there are three are three males and three females. There are two father. C is aunt of F who is the grandson of A. D is the daughter in law of E who is mother of C. What is the relation between D and F ?

(a) Father-son

(b) Sister-brother

(c) Sibling

(d) Mother-son

Q 134.

Five persons Anurag, Arjun, Ajay, Atul, and Anand live in a storey building at different floors. Anurag lives above Ajay but below Anand. Atul lives above Ajay but above Atul. In which floor does Anujlive ?

(a) 2nd

(b)3rd

(c) 4th

(d) Either (b) or (c)

Q 135.

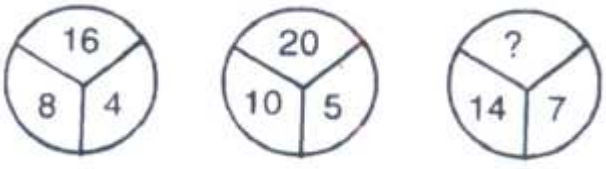

What is the missing number?

(a) 22

(b) 24

(c) 28

(d) 27

Q 136.

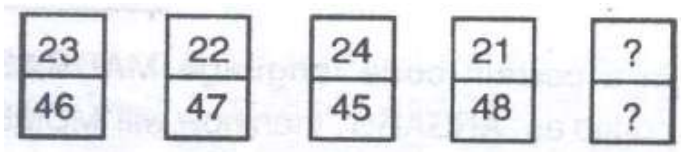

Insert the missing number.

(a) $\frac{24}{45}$

(b) $\frac{23}{46}$

(c) $\frac{25}{44}$

(d) $\frac{25}{48}$

Q 137.

There are fifty birds on a tree. A hunter shot at them with a rifle and three birds fell dead. How many birds were left on the tree?

(a) 47

(b) 45

(c) 46

(d) None

Q 138.

Ram is older than shyam and Raju. Raju is older than Kumar. Sachin is Younger than Shyam but older than Kumar. Sachin is Younger than Raju. Ram is younger than Saurav. Who is the oldest man?

(a) Ram

(b) Shyam

(c) Raju

(d) Saurav

Q 139.

Sheetal beats Hema at Tennis but losses to Monica. Sonali usually wins against Hema, sometimes against Sheetal, but never against Monica. Who is the weakest player?

(a) Sheetal

(b) Hema

(c) Sonali

(d) Monica

Direction for question 140: Read the information and answer the question given below:

'A + B' means 'A is the daughter of B'.

'A x B' means 'A is the son of B'. and

'A - B' means 'A is the wife of B'

Q 140.

If T – S x B – M, which of the following is not true?

(a) B is mother of S.

(b) M is the husband of B.

(c) T is the daughter of M.

(d) T is the daughter-in-law of B.

ENGLISH

Directions (Q. 141 - 144): The passage given below is followed by a set of question. Choose the best answer for each question.

PASSAGE - 1

Given overwhelming evidence for the primacy of sociocultural factors in determining both drinking patterns and their consequences, it is clear that ethnographic research findings on the social and cultural roles of alcohol may have important implications for policy-makers – particularly in areas such s Europe where economic and political 'convergence' could have significant impact on drinking – cultures and their associated lifestyles.

In this context, it is essential for those concerned with policy and legislation on alcohol to have a clear understanding of the sociocultural functions and meanings of drinking. This passage outlines the principal conclusions that can be drawn from the available cross-cultural material regarding the symbolic

uses of alcoholic beverages, the social functions of drinking-places and the roles of alcohol in transitional and celebratory celebratory rituals.

From the ethnographic material available, it is clear that in all cultures where more than one type of alcoholic beverage is available, drinks are classified in terms of their social meaning. And the classification of drinks is used to define are 'socially neutral': every drink is loaded with symbolic meaning, every drink conveys a message. Alcohol is a symbolic vehicle for manipulating cultural systems, values, interpersonal relationships, behavioral norms and expectations. Choice of beverage is rarely a matter of personal taste.

At the simplest level, drinks are used to define the nature of the occasion. In many Western cultures, for example, champagne is synonymous with celebration, such that is champagne is ordered or served at an otherwise 'ordinary' occasion, someone will invariably ask "What are we celebrating?"

In the Weiner Becken in Austria, sekt is drunk on formal occasions, while schnapps is reserved for more intimate, convivial gatherings – the type of drink served defines both the nature of the event and the social relationship among among the drinkers. The choice of drink also dictates behavior, to the extent that the appearance of a bottle of schnapps can prompt a switch from the 'polite' form of address, sie, to the highly intimate du.

Q 141.

According to the author.

(a) Drinks are classified in order to define the economic scenario of the country.

(b) Drinks are classified in order to depict the real-life political situation of the world

(c) Drinks are classified in order to define the social world.

(d) Drinks are classified on the basis of public demand.

Q 142.

All of the following are true in terms of the passage except:

(a) Champagne is similar to celebration in Western countries.

(b) Drink determines the behavior of the person.

(c) Every drink carries a symbolic meaning with it.

(d) All alcoholic drinks are "socially neutral".

Q 143.

The author states the different functions of drinking in order to:

(a) describe that drinking is socially positive.

(b) the names of different drinks and the occasions when they are consumed.

(c) bring about the hidden aspects of the Western culture.

(d) emphasize that alcohol is a symbolic representation of determining cultural values, relationships and behavioural patterns.

Q 144.

Which of the following words is closest in meaning to the word “convivial” used in the fifth paragraph of the passage?

(a) Genial

(b) Intimidate

(c) Harassing

(d) Rude

Directions (Q. 145 - 146) Eachquestion below consists of a word, followed by four. Choose the word that is most nearly the same in meaning to the word given in the question.

Q 145.

Incongruous

(a) regular

(b) fighting

(c) discordant

(d) mandatory

Q 146.

Felicity

(a) jubliation

(b) encouragement

(c) discordant

(d) pleasant

Direction for question 147 : Choose the active form of the sentence given below :

Q 147

Akki was made to join the art academy because of his father's interest.

(a) Akki was forced to join the art academy because of his father's interest.

(b) Akki took the decision of joining the art academy because of his father's interest.

(c) Akki's father is responsible for his joining of the art academy.

(d) Akki joined the art academy because of his father's interest.

Directions (Q. 148 - 149): Fill in the blanks with the suitable collective nouns from the options given below the sentences.

Q 148.

They were delighted to see a _____ of fish near the bank of the river.

(a) platoon

(b) shoal

(c) tidings

(d) meeting

Q 149.

Children were exited to see a _____ of candies.

(a) mint

(b) shoal

(c) tidings

(d) meeting

Q 150.

Further complicating the situation in the US is the fact that whatever decision is made can be overruled by the family.

(a) that whatever decision is made can be overruled by the family

(b) Whatever decision is made can be overruled by the family

(c) that what decision is made can be overruled by the family

(d) that whatever decision is made can be ruled by the family